Identify Domain & Range Review; Increasing/Decreasing/Constant Intervals WS

Pre-Calculus Name:_____ Hour:_____

In #1-6, identify the open intervals where the function is increasing, decreasing or constant. Leave all answers in interval notation.

1.

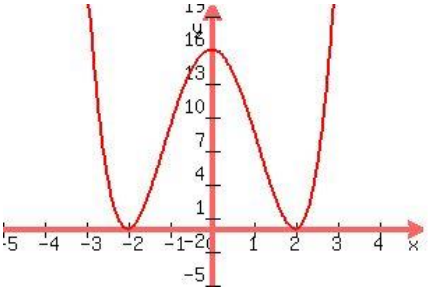

Increasing:

Decreasing:

Constant:

2.

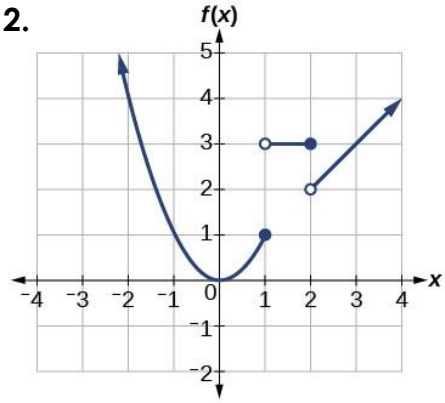

Increasing:

Decreasing:

Constant:

3.

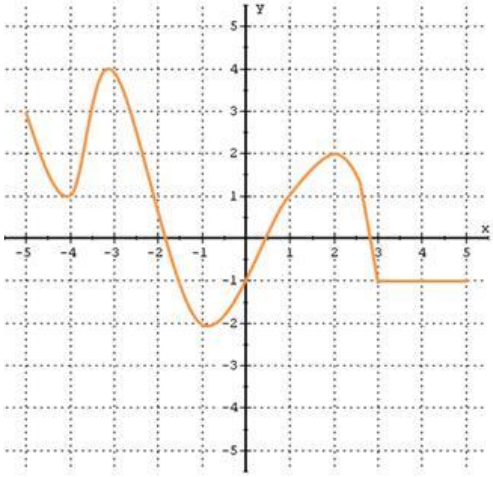

Increasing:

Decreasing:

Constant:

4.

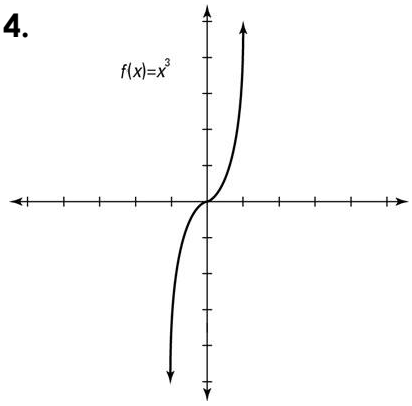

Increasing:

Decreasing:

Constant:

5.

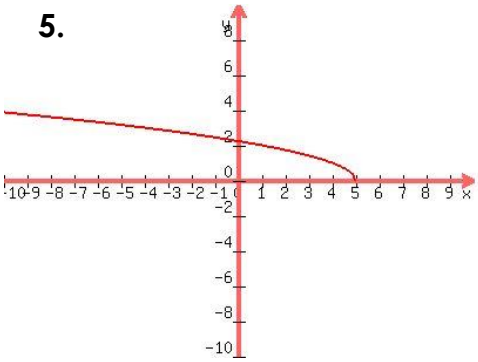

Increasing:

Decreasing:

Constant:

6.

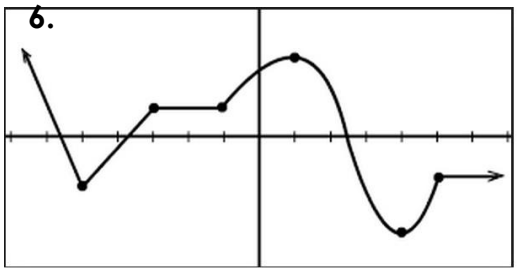

Increasing:

Decreasing:

Constant: