HW on characteristics of a Graph Name: _____ Date: _____

For each graph of a function, state the domain, range, the x-intercept(s), and the intervals on which the function is positive or negative and increasing or decreasing.

1.

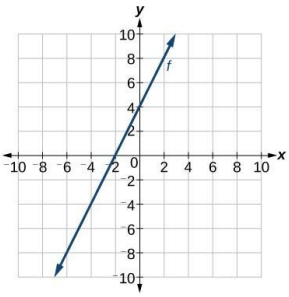


Domain: _____

Range: _____

x-int(s): _____

Positive: _____

Negative: _____

Increasing: _____

Decreasing: _____

2.

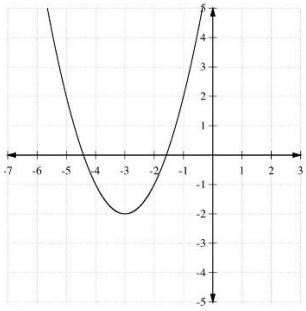

Domain: _____

Range: _____

x-int(s): _____

Positive: _____

Negative: _____

Increasing: _____

Decreasing: _____

3.

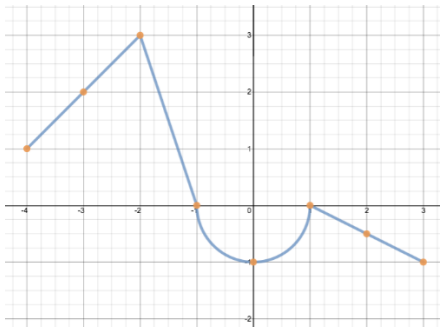

Domain: _____

Range: _____

x-int(s): _____

Positive: _____

Negative: _____

Increasing: _____

Decreasing: _____

4.

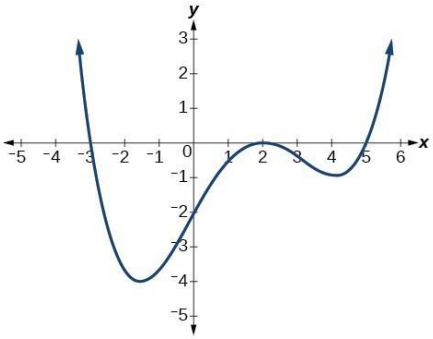


Domain: _____

Range: _____

x-int(s): _____

Positive: _____

Negative: _____

Increasing: _____

Decreasing: _____